
















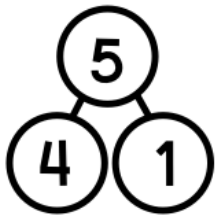
"Number Boss"

How to Play

Roll a dice,

Fill in the "boss number", the top circle

Complete the other circles to find how many different ways you can make the number



Can you use 2 dice?


Roll 2 dice,

Add the 2 numbers together.

Fill in the "boss number", the top circle

Complete the other circles to find how many different ways you can make the number

adding two dice



The diagram shows a 4x4 grid of addition problems. Each problem consists of three circles: a top circle (the "boss number") and two bottom circles. The first problem in the top-left corner is filled in: the top circle contains the number 9, and the two bottom circles contain the numbers 5 and 4. The remaining 15 problems in the grid are empty, with all circles blank.