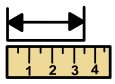
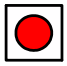
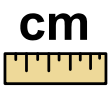

Measuring in centimetres

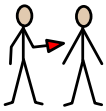
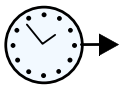
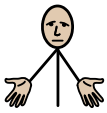
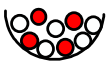
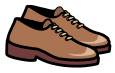
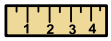

You will need some shoes and a ruler. If

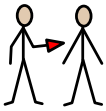
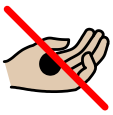
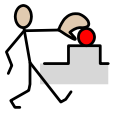
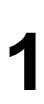

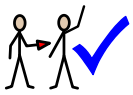
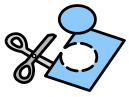
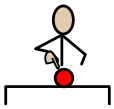

you have not got one you can cut out the one

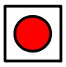
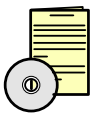

in the resources.

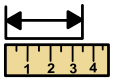
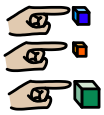
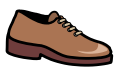
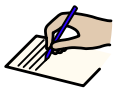
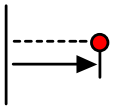
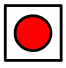

Measure each shoe, and write its length in

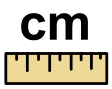

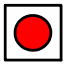
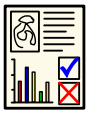

centimeters in the chart.

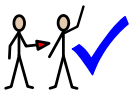
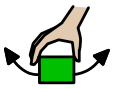
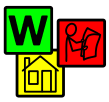

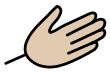
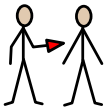
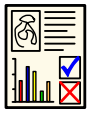

You can use the symbols to help you record

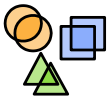
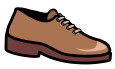
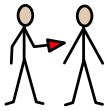
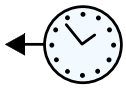
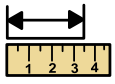

the type of shoe you have measured.

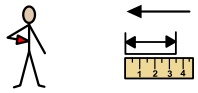

I measured

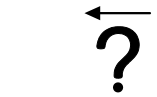

It was

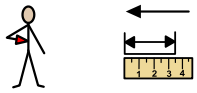

I measured

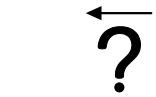

It was

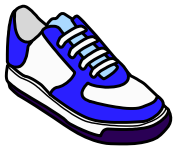
Trainer

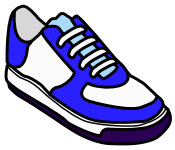
Trainer

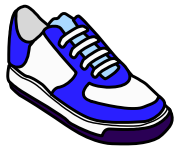
Trainer

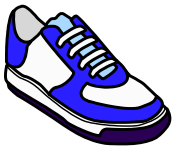
Trainer

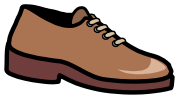
Shoe

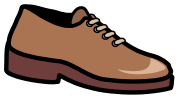
Shoe

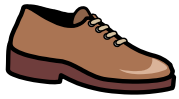
Shoe

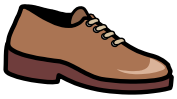
Shoe

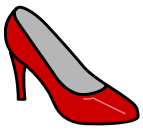
Shoe

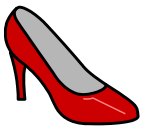
Shoe

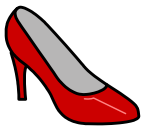
Shoe

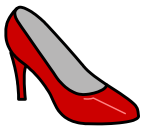
Shoe

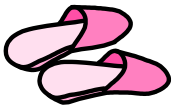
Slipper

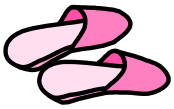
Slipper

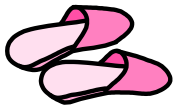
Slipper

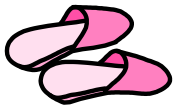
Slipper

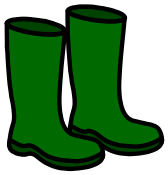
Boot

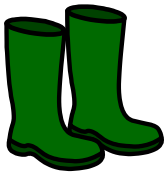
Boot

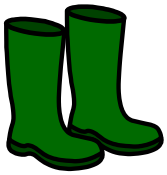
Boot

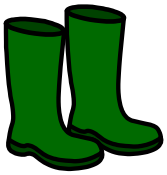
Boot

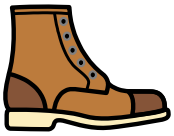
Boot

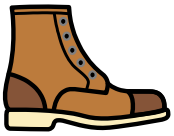
Boot

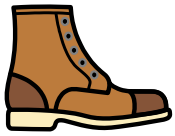
Boot

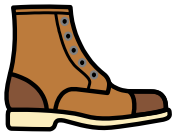
Boot