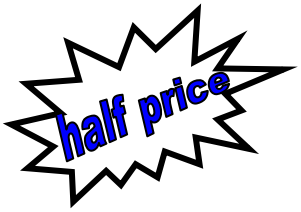

The Firework shop half price sale money maths:

Task 1: Count the amount each firework costs and write in the box.
Task 2: Find out how much half price will be. Remember when you want to find out half price you divide or share between 2. Write your answer in the box.

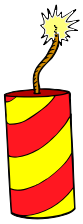	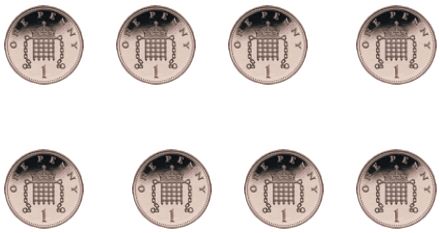	How much does it cost?	How much is half price?
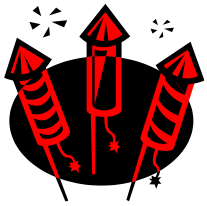	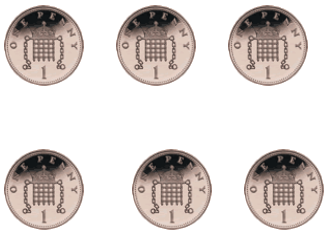	How much does it cost?	How much is half price?
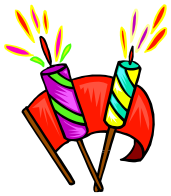	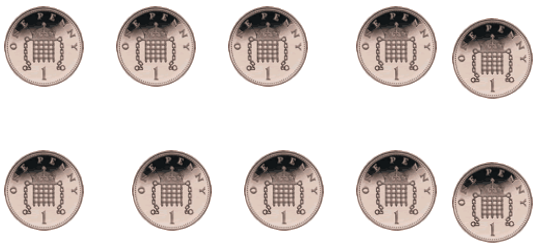	How much does it cost?	How much is half price?
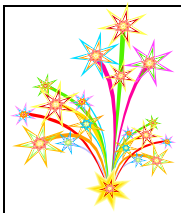	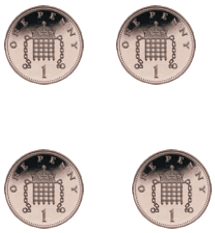	How much does it cost?	How much is half price?

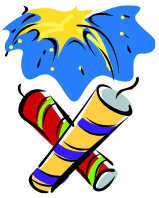	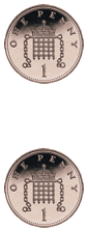	How much does it cost?	How much is half price?
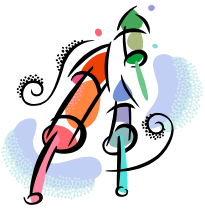	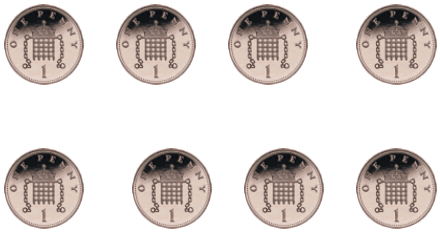	How much does it cost?	How much is half price?
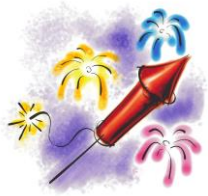	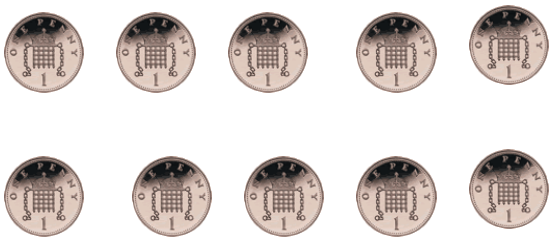	How much does it cost?	How much is half price?
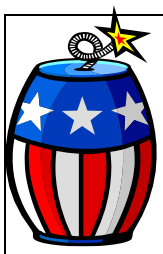	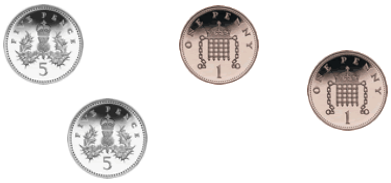	How much does it cost?	How much is half price?
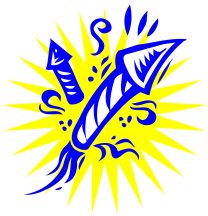	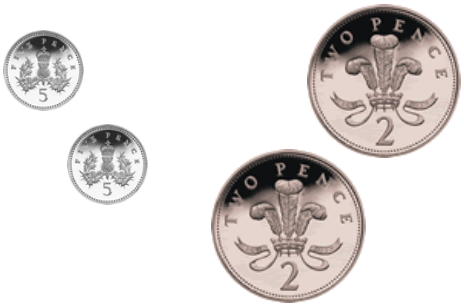	How much does it cost?	How much is half price?

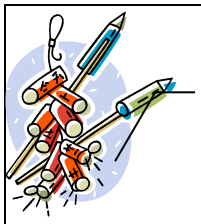 20p	Can you draw the coins you would use?	How much is half price?
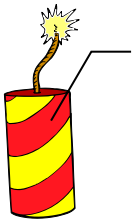 28p	Can you draw the coins you would use?	How much is half price?
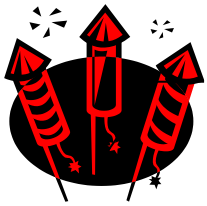 36p	Can you draw the coins you would use?	How much is half price?
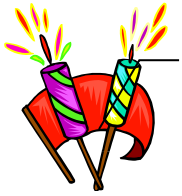 50p	Can you draw the coins you would use?	How much is half price?
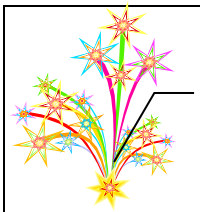 64p	Can you draw the coins you would use?	How much is half price?