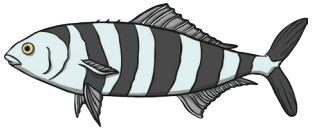

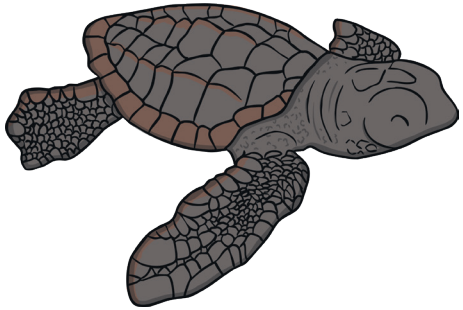

How many cubes long is the fish?

twinkl.com

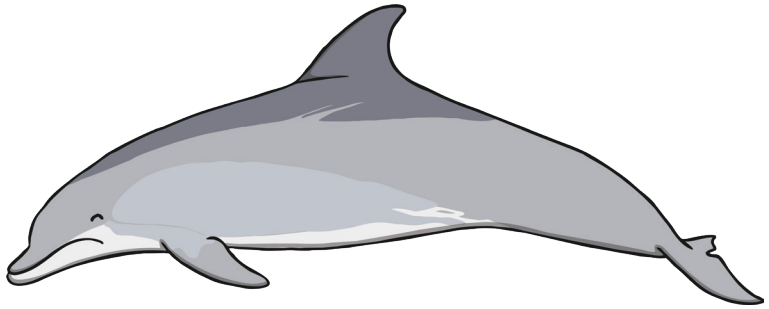

How many cubes long is the turtle?

twinkl.com

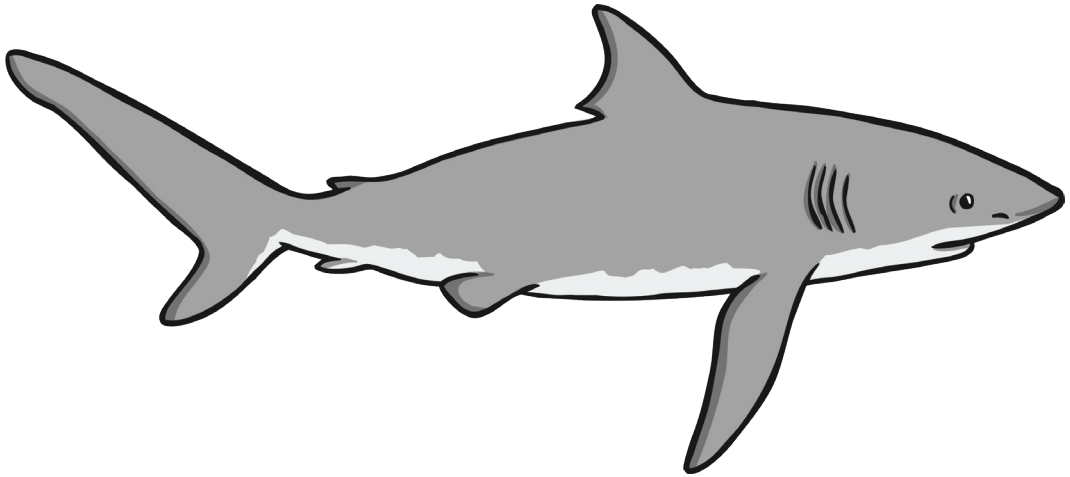

How many cubes long is the dolphin?

twinkl.com

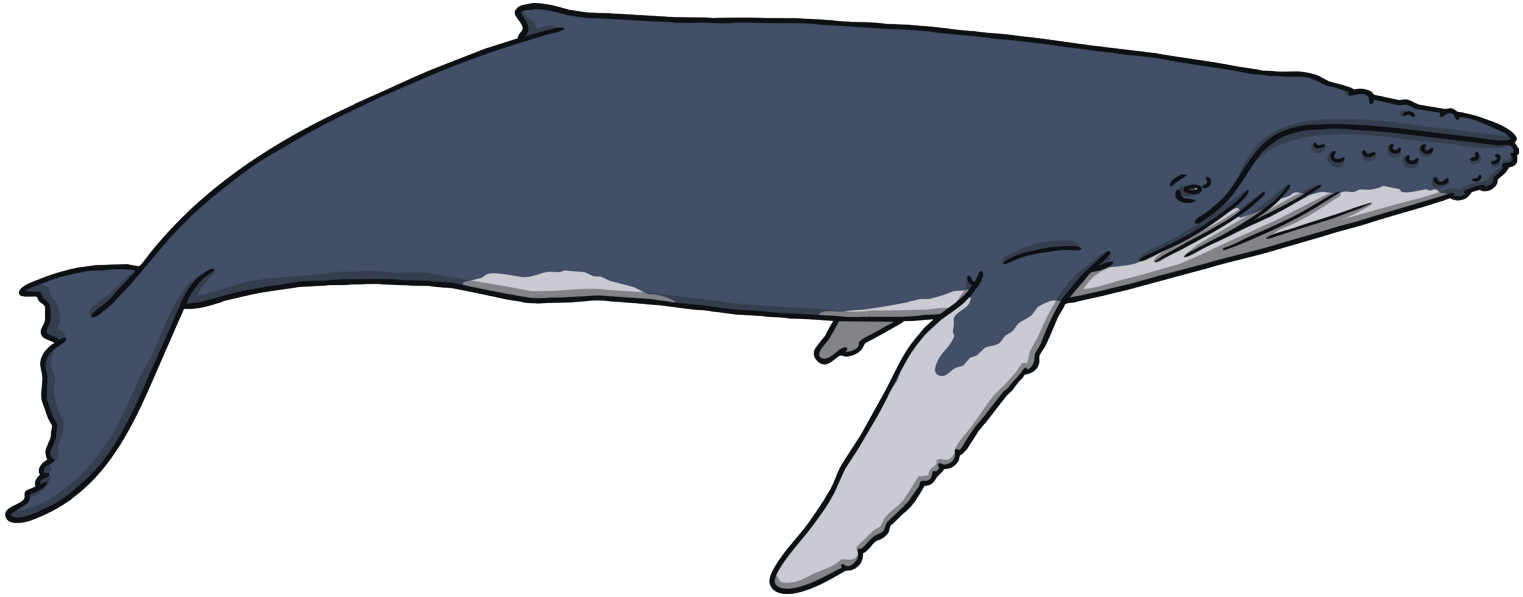

How many cubes long is the shark?

twinkl.com

How many cubes long is the whale?

twinkl.com