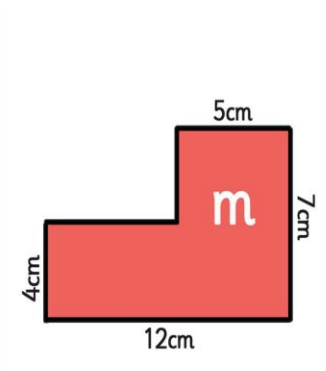

Find the perimeter of these shapes.

Remember it is the distance all the way around the shape. Remember to write your number sentence and show your workings in the box.

I have done the first one for you.

Number sentence: 4cm+5cm+7cm+12cm=

4
5
7
12
18

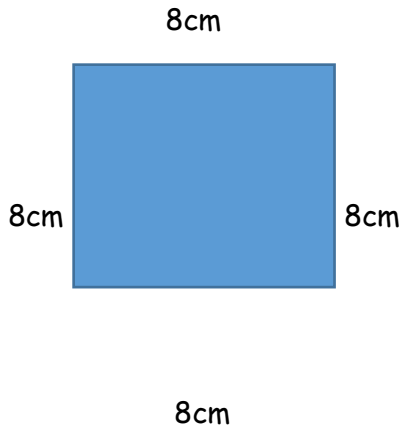

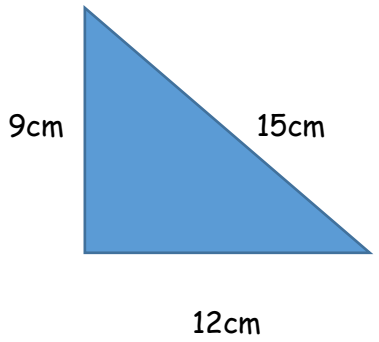

Number sentence:

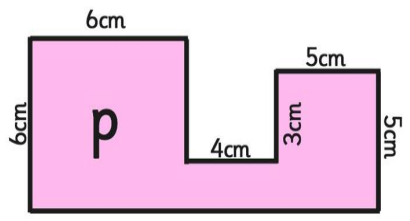

Number sentence:

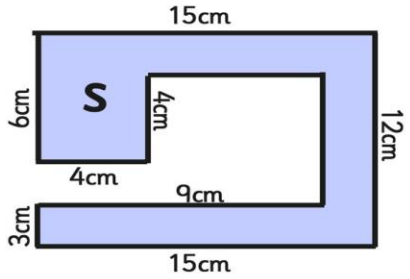

Number sentence:

*not to scale

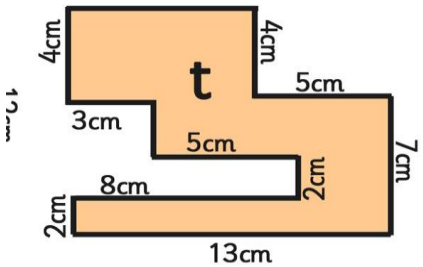

Number sentence:

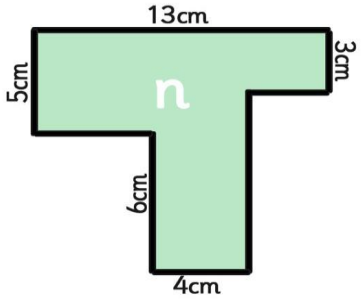

Number sentence:

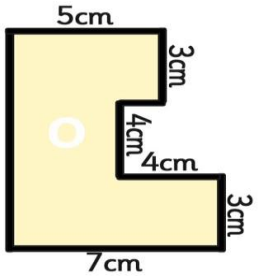

Number sentence:

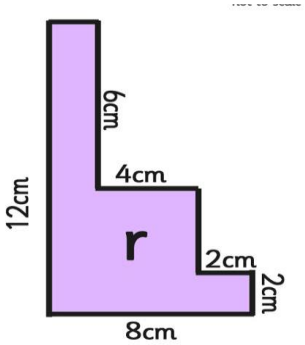

Number sentence: