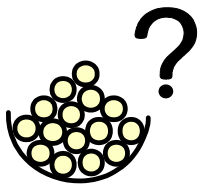

How many

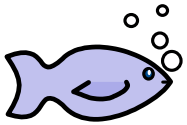

fish

can

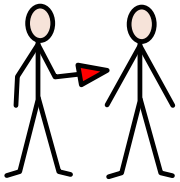

you

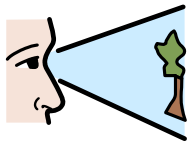

see....?

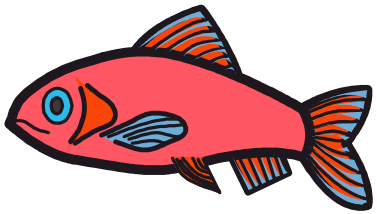

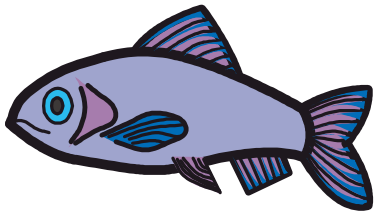

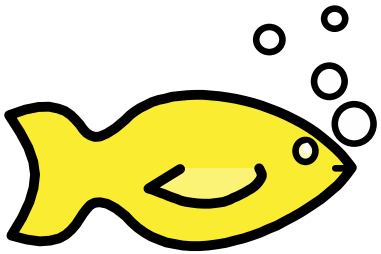

0	**1**	**3**	**4**
0	1	3	4

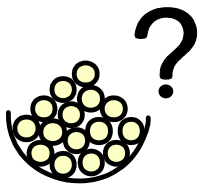

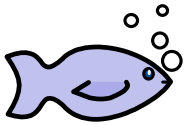

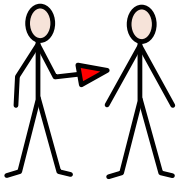

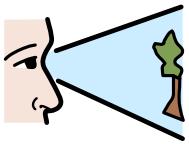

How many fish can you see....?

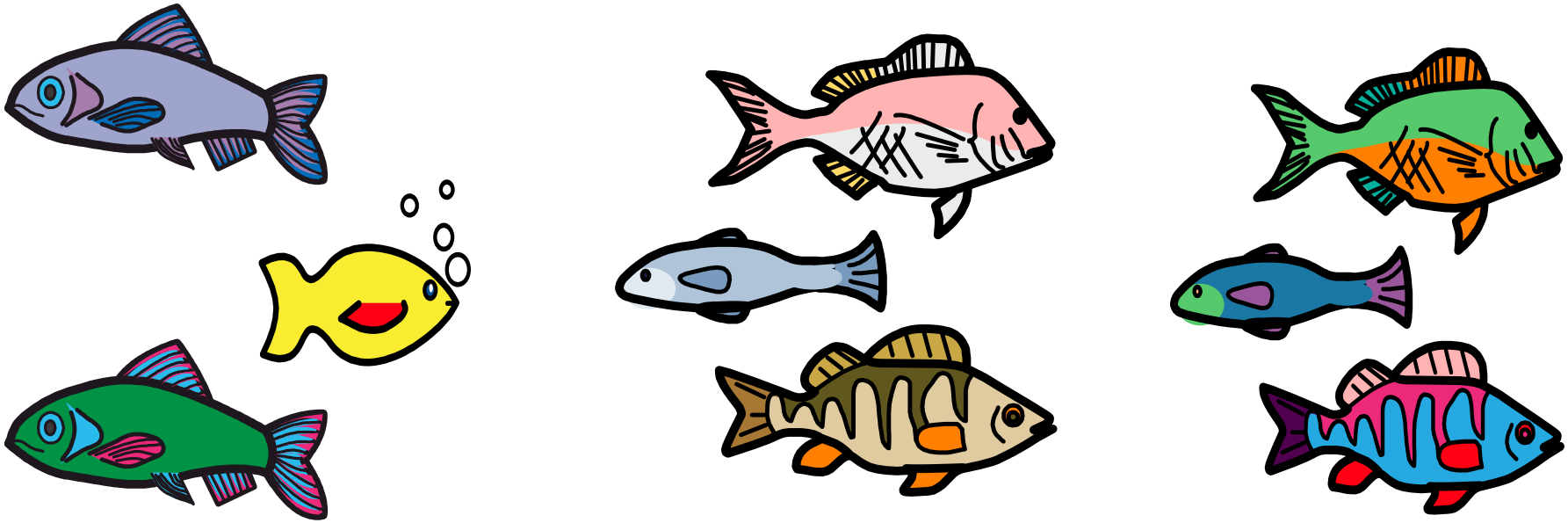

10 10	**6** 6	**4** 4	**9** 9

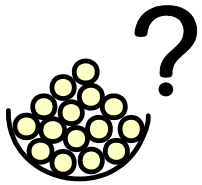

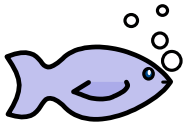

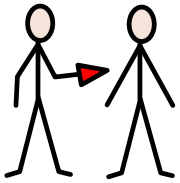

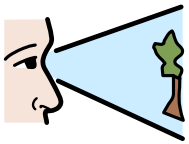

How many fish can you see....?

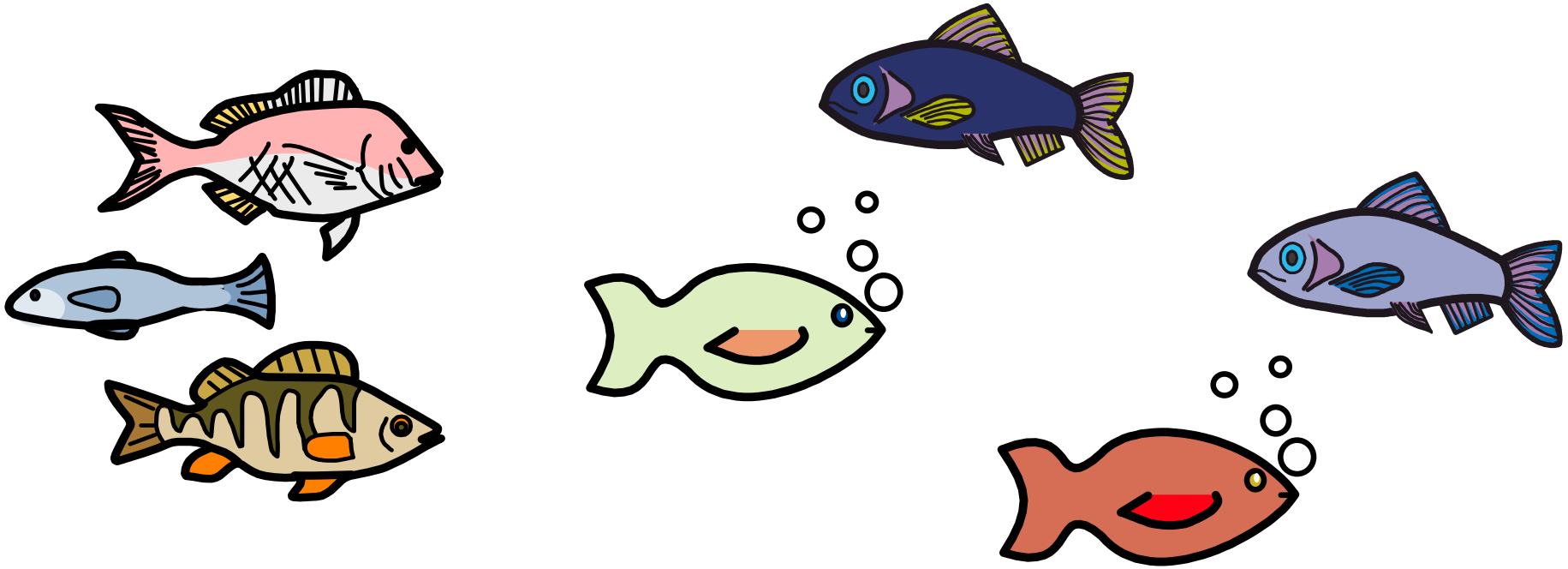

9	**6**	**5**	**7**
9	6	5	7

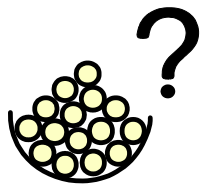

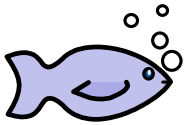

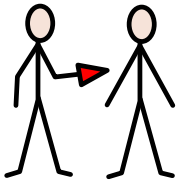

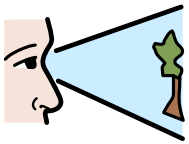

How many fish can you see....?

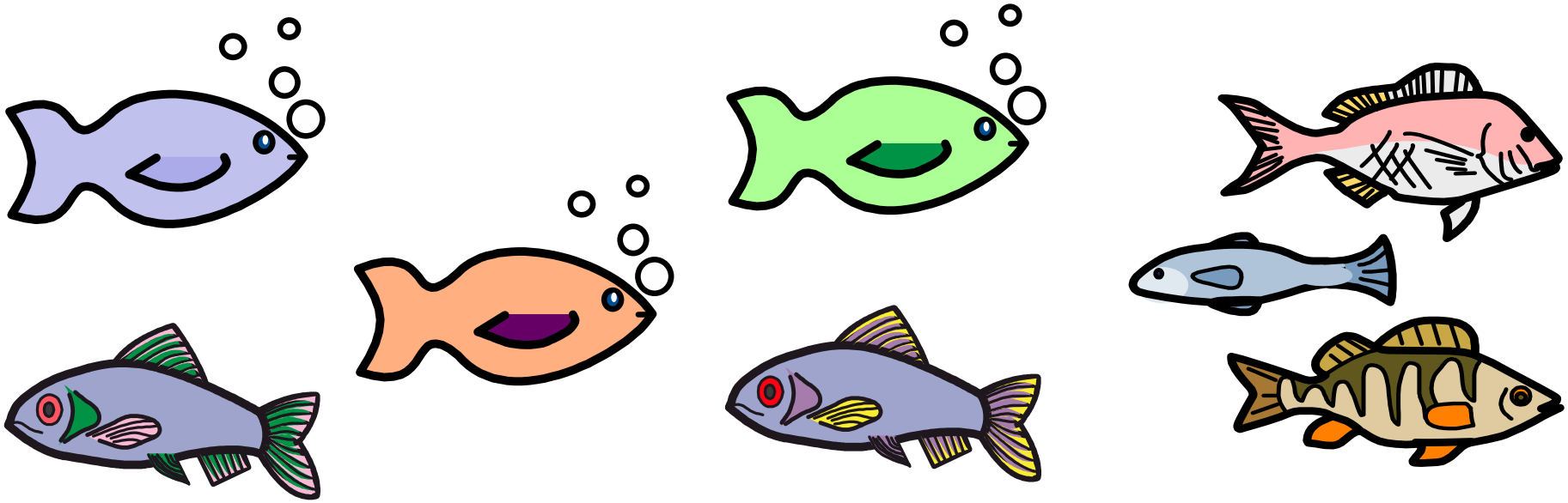

5	**10**	**8**	**6**
5	10	8	6

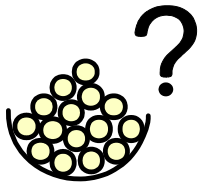

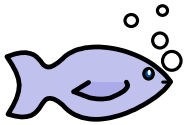

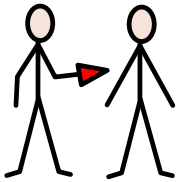

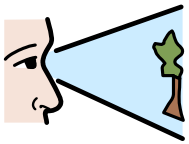

How many fish can you see....?

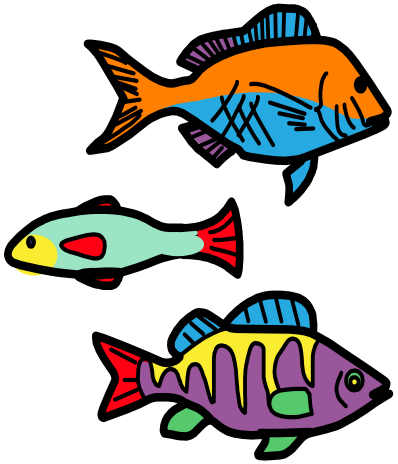

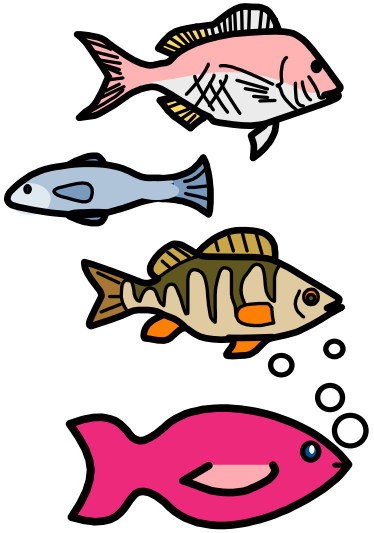

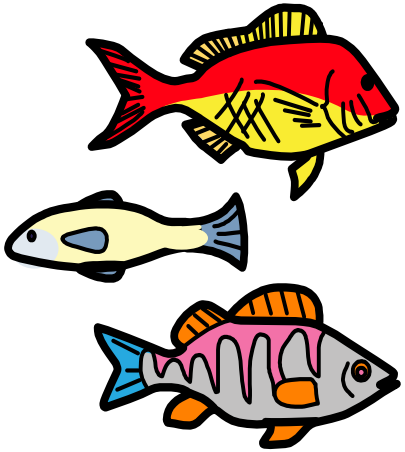

7 7	**4** 4	**10** 10	**8** 8

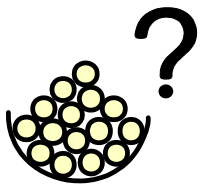

How many

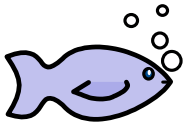

fish

can

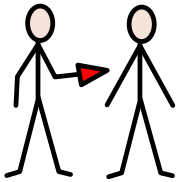

you

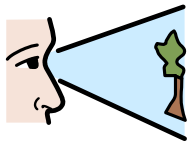

see....?

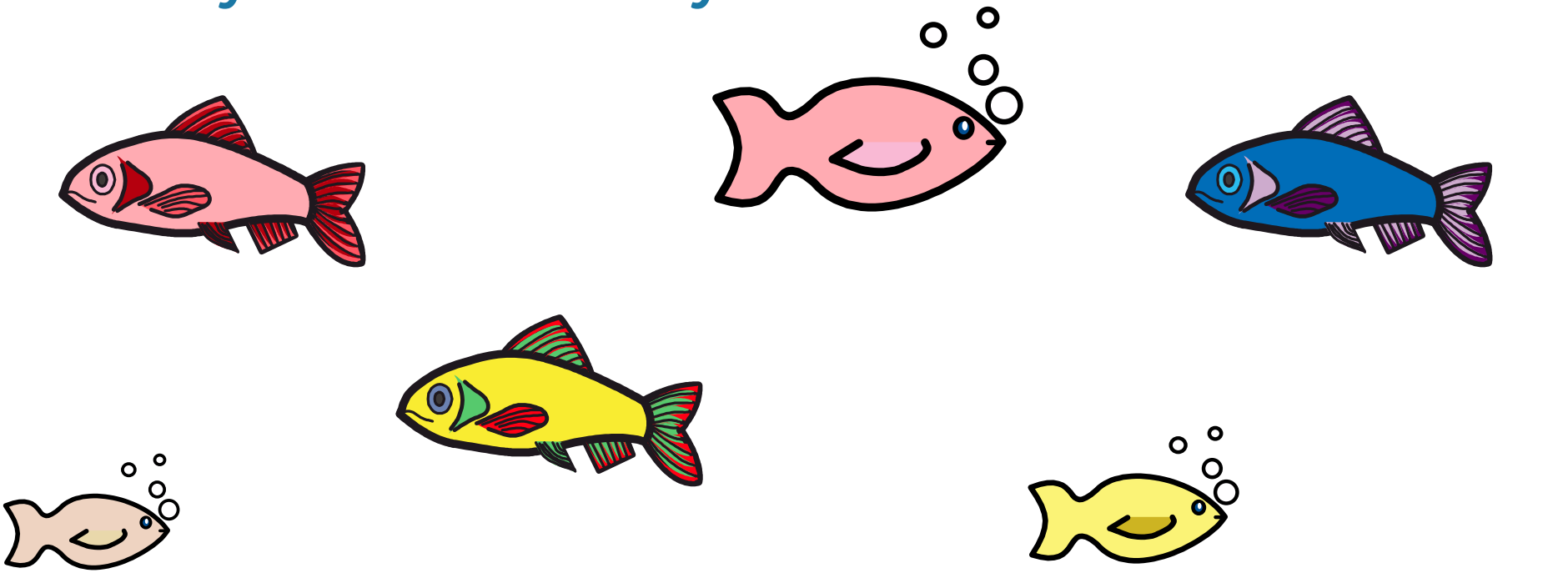

2	**4**	**6**	**8**
2	4	6	8

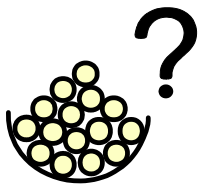

How many

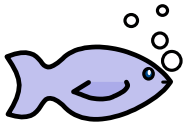

fish

can

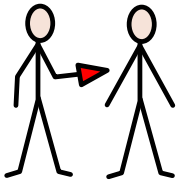

you

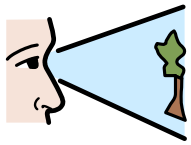

see....?

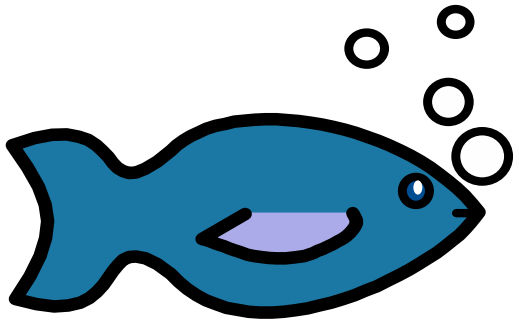

2 2	**4** 4	**3** 3	**1** 1

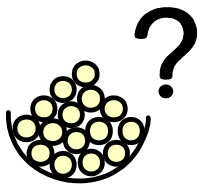

How many

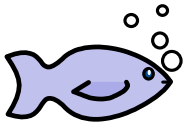

fish

can

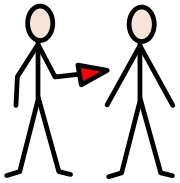

you

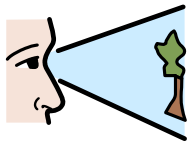

see....?

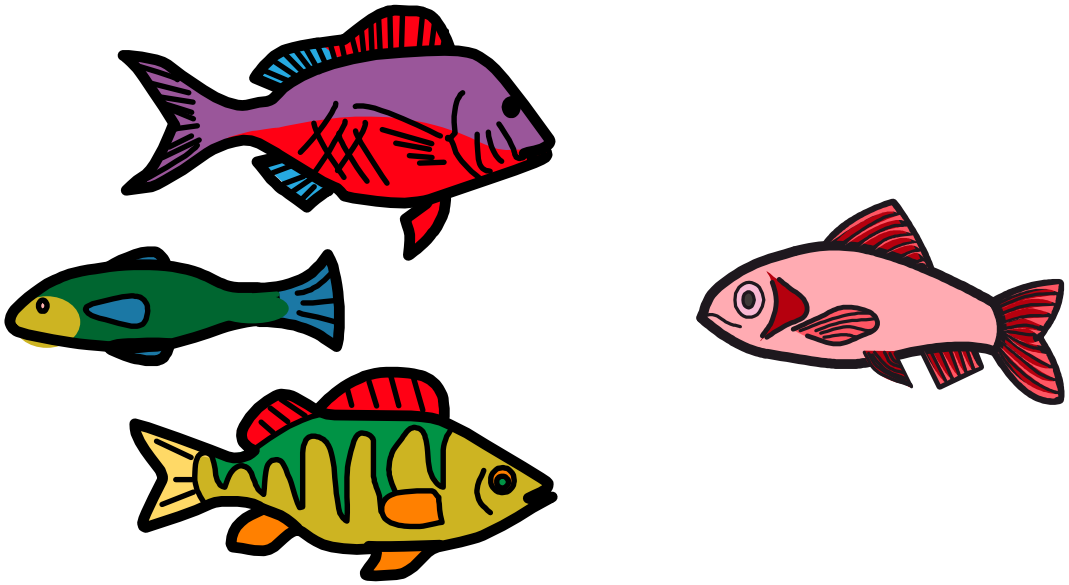

4 4	**7** 7	**3** 3	**6** 6

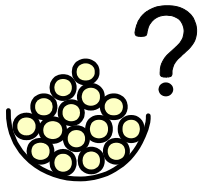

How many

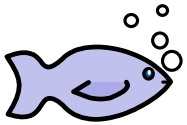

fish

can

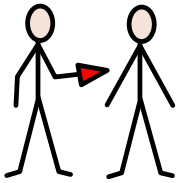

you

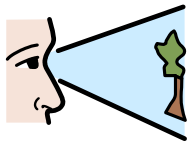

see....?

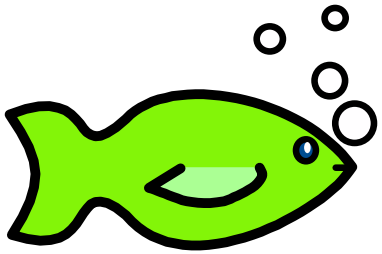

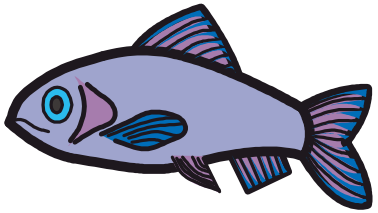

0	**1**	**2**	**3**
0	1	2	3

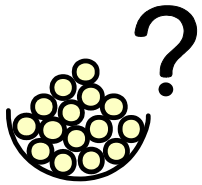

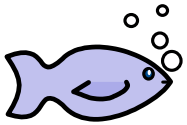

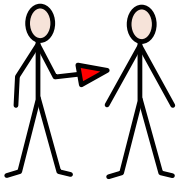

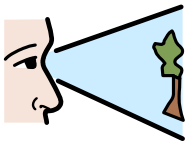

How many fish can you see....?

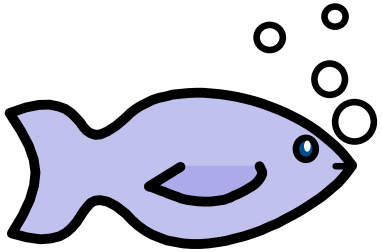

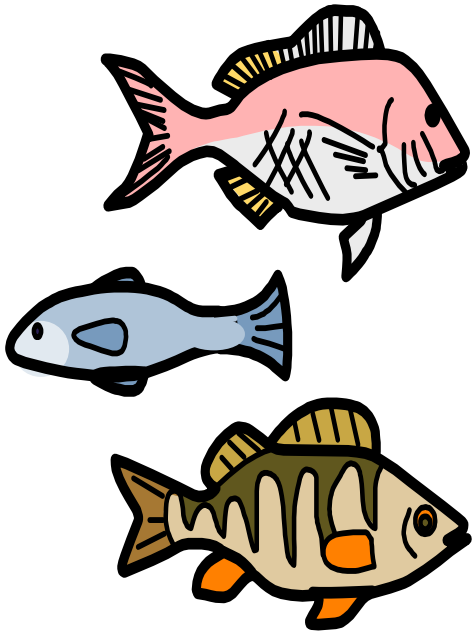

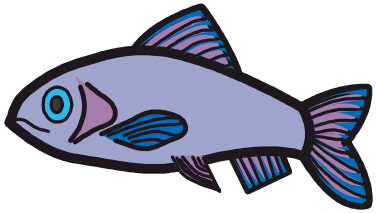

8 8	**10** 10	**4** 4	**5** 5