Reading and understanding data

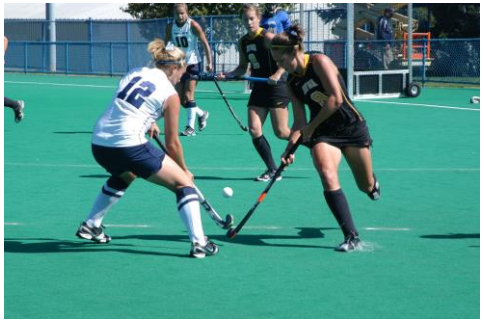

Look at the information in the charts below and answer the questions:

2010 Hockey Season

Name	Played	Won	Drew	Lost
Sam	10	5	5	0
Joe	9	4	4	1
Paul	11	6	2	3
Tim	12	5	3	5
Rose	10	3	4	3
Sue	10	8	1	1
Zoe	12	4	4	4
Mike	11	7	0	4
Nina	8	1	2	5

2011 Hockey Season

Name	Played	Won	Drew	Lost
Sam	15	5	5	5
Joe	12	2	0	10
Paul	11	5	1	5
Tim	12	1	2	9
Rose	11	5	0	6
Sue	9	9	0	0
Zoe	14	4	4	6
Mike	14	10	2	2
Nina	10	5	3	2

1. Who played the most games in 2010?

2. Who played the most games in 2011?

3. Who played the least games in 2010?

4. Who played the least games in 2011?

5. Who lost the most games in 2010?

6. Who lost the most games in 2011?

7. How many more games did Sam play in 2011?

8. How many fewer games did Sue play in 2011?

9. Who won the same number of games in each season?

10. Who lost the same number of games in both season?

11. How many more games did Zoe, Mike and Nina play altogether in 2011 than in 2010?

12. What is the difference in the number of games that Tim lost in 2011 to 2010?

13. Who won and drew the same number of games in 2010 and 2011?

14. Who do you think was the best player in 2010? Why?

15. Who do you think was the best player in 2011? Why?

Self-Evaluation:

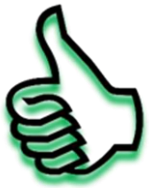

Easy

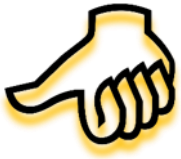

Tricky

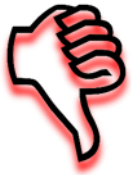

Too hard

I think this because;