Name: _____ Date: _____

Matching Equivalent Fractions

Equivalent fractions have an equal value, but they may look different.

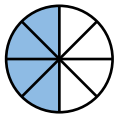

is equivalent to

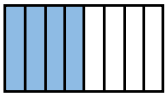

Both visual models represent the fraction $\frac{4}{8}$

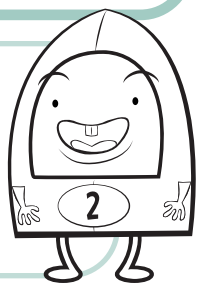

Part 1: Visual Models

Directions: *Draw a line to match equivalent fractions.*

1.

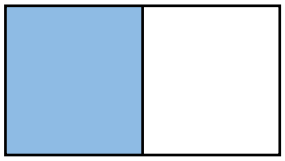

2.

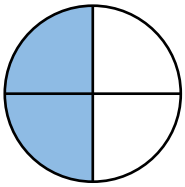

3.

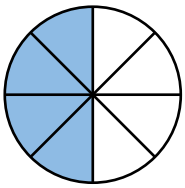

4.

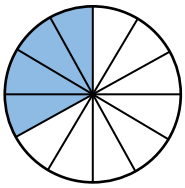

5.

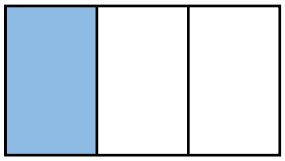

6.

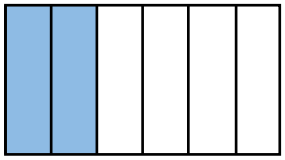

A.

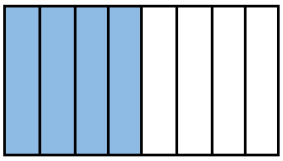

B.

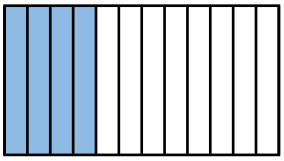

C.

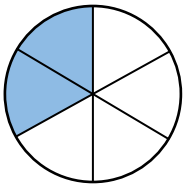

D.

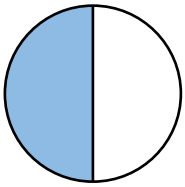

E.

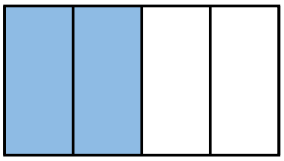

F.

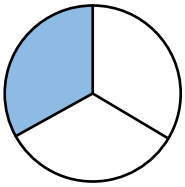

education.com

Copyright © 2018 Education.com LLC All Rights Reserved
More worksheets at www.education.com/worksheets